A. Name the special days of the year and the months they are in.

1.

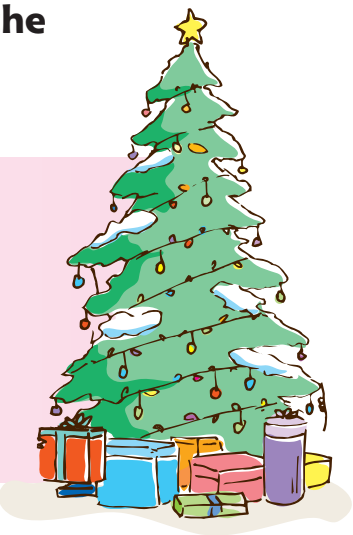

C ___ r ___ ___ ___ m ___ ___ Day

in D ___ ___ e ___ ___ er

2.

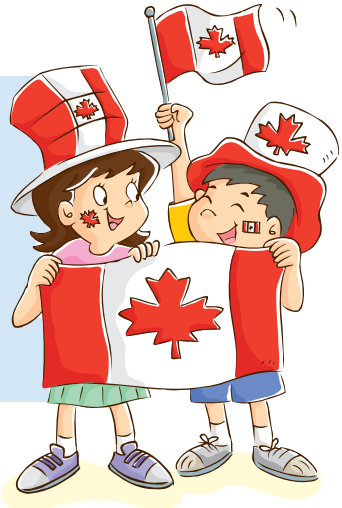

C ___ n ___ ___ a Day

in J ___ ___ ___

3.

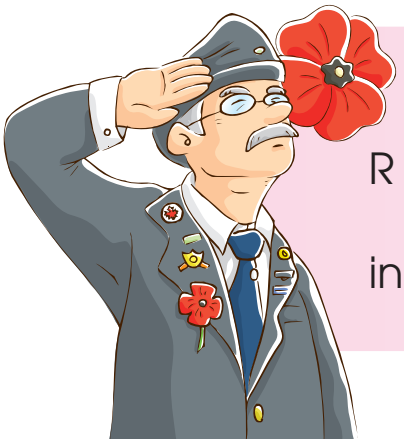

R ___ me ___ ___ ___ an ___ ___ Day

in N ___ ___ ___ m ___ ___ ___

4.

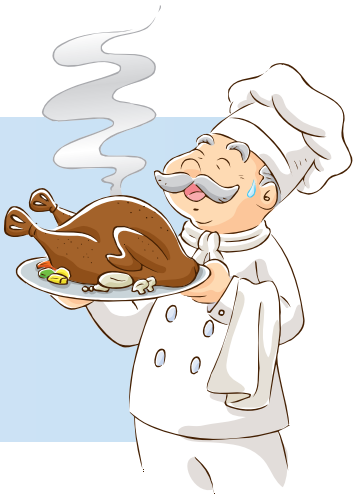

Th ___ ___ ___ s ___ ___ ___ ___ ___ g

Day in O ___ ___ ___ ___ ___ ___

B. Label the directions.

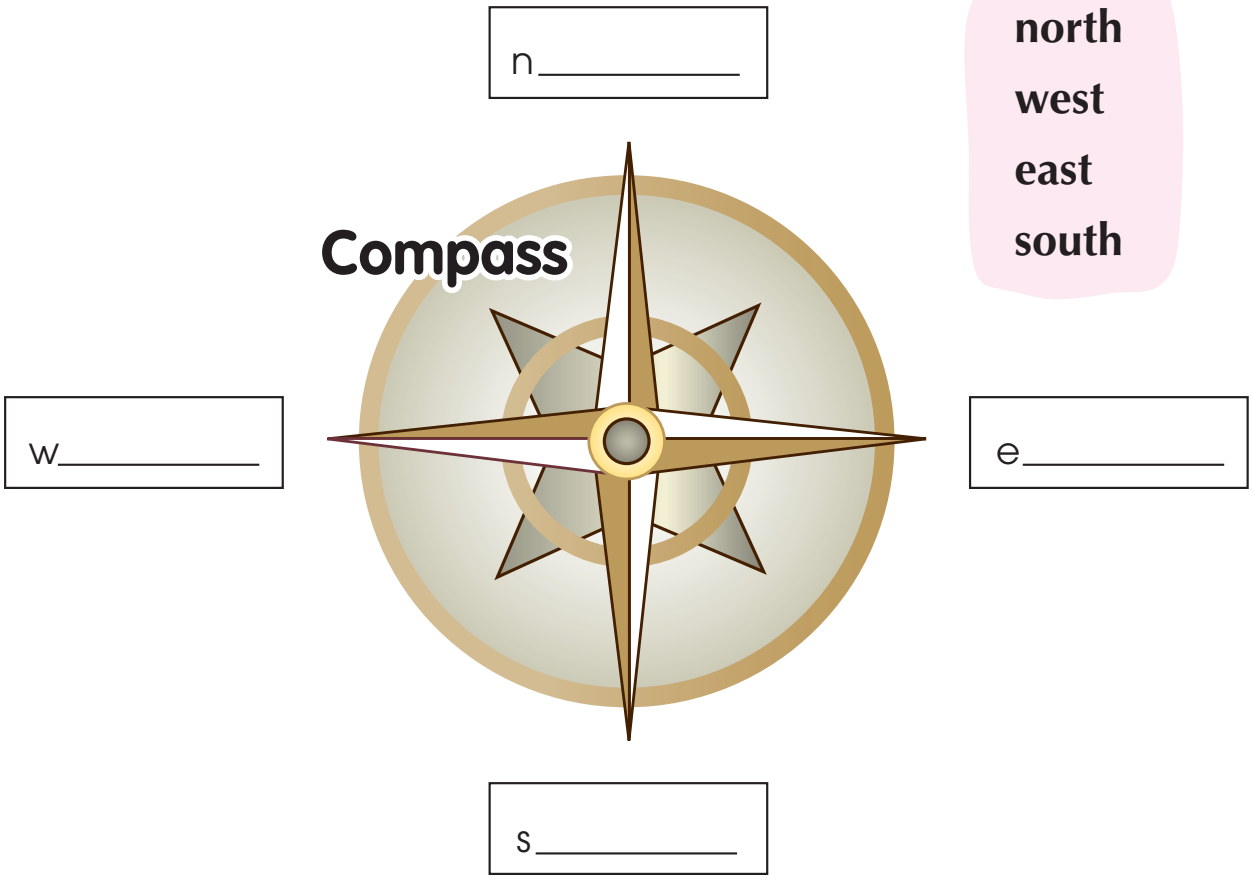

north
west
east
south

C. Read the map and fill in the blanks.

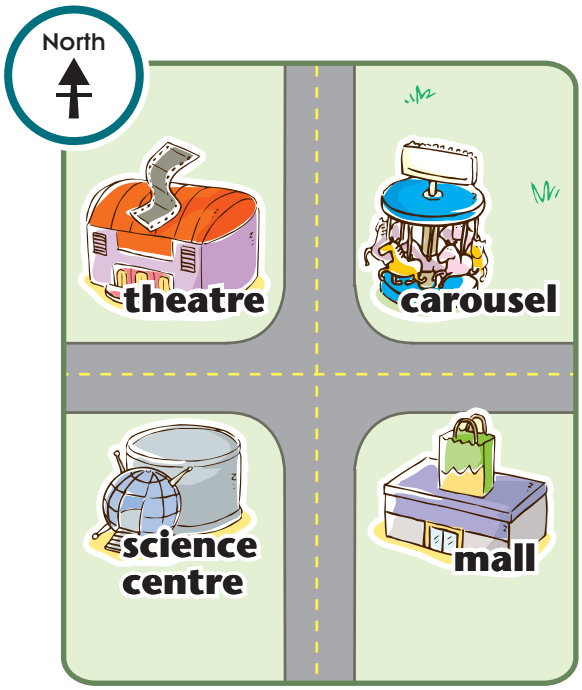

1. The carousel is to the
   - _____ of the mall.
   - _____ of the theatre.

2. The science centre is to the
   - _____ of the mall.
   - _____ of the theatre.